Geometry

Name_____

# Parallelograms

Look at the given information/markings on the quadrilaterals provided. Decide whether the figure can be called a parallelogram and circle YES or NO. **If you answer YES, EXPLAIN HOW YOU KNOW.**

1.

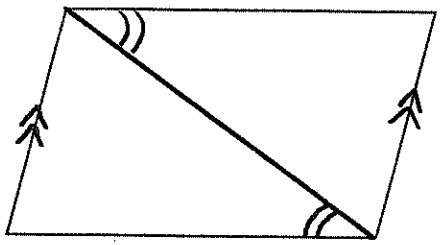

YES NO

Explain:_____

2.

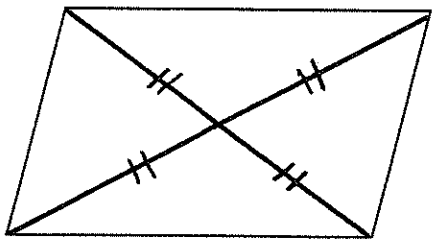

YES NO

Explain:_____

3.

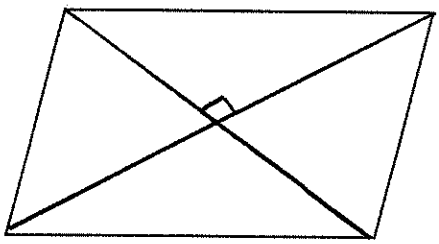

YES NO

Explain:_____

4.

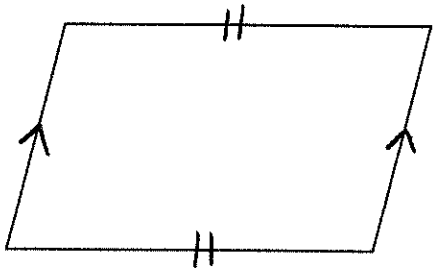

YES NO

Explain:_____

5.

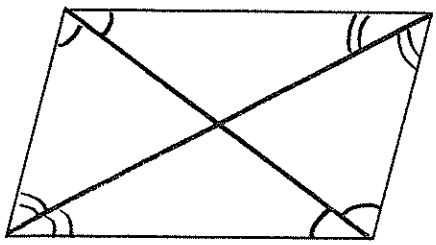

YES NO

Explain:_____

6.

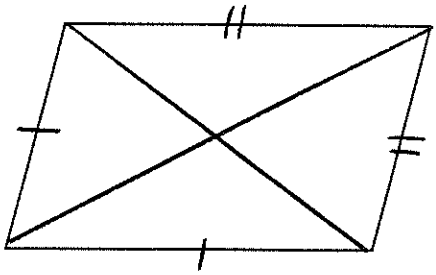

YES NO

Explain:_____

7.

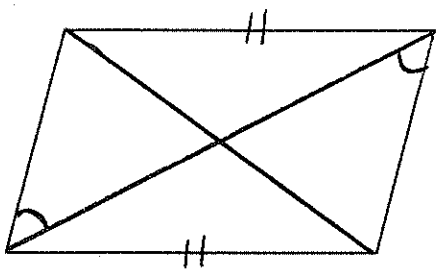

YES NO

Explain:_____

8.

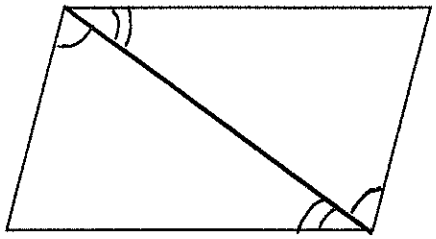

YES NO

Explain:_____

9.

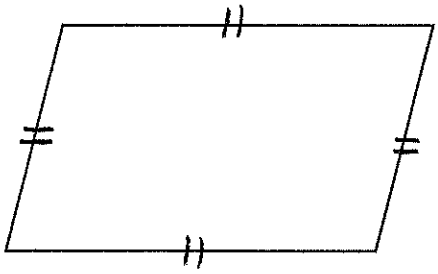

YES NO

Explain:_____

10.

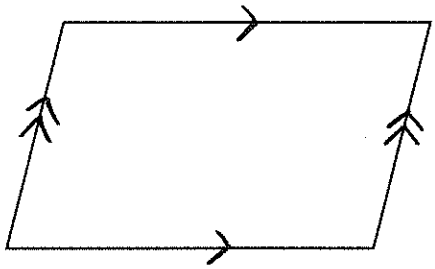

YES NO

Explain:_____

11.

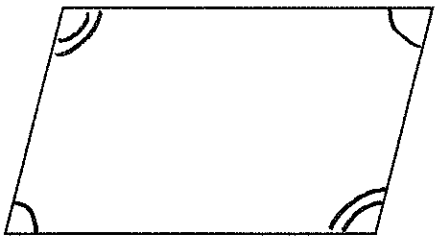

YES NO

Explain:_____

12.

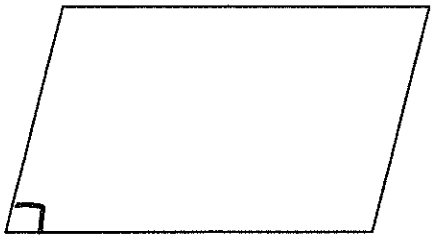

YES NO

Explain:_____